Name: _____ Period: _____

Triple Beam Balance Practice

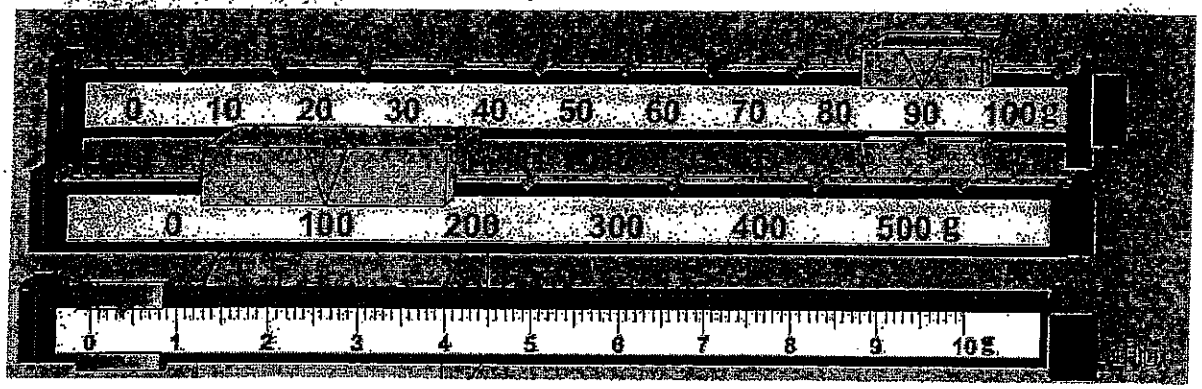

Record the mass show on each balance. Remember to include both the value on the beams and the unit of measurement.

1. _____

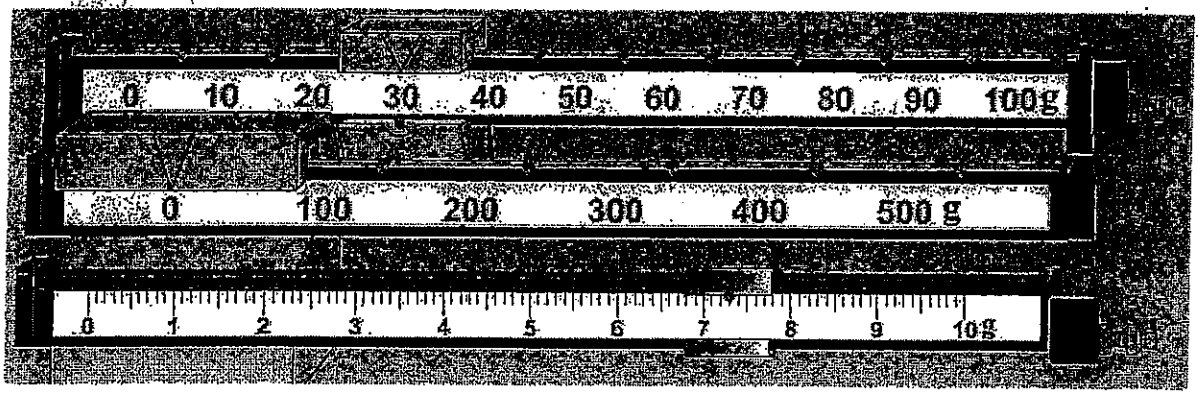

2. _____

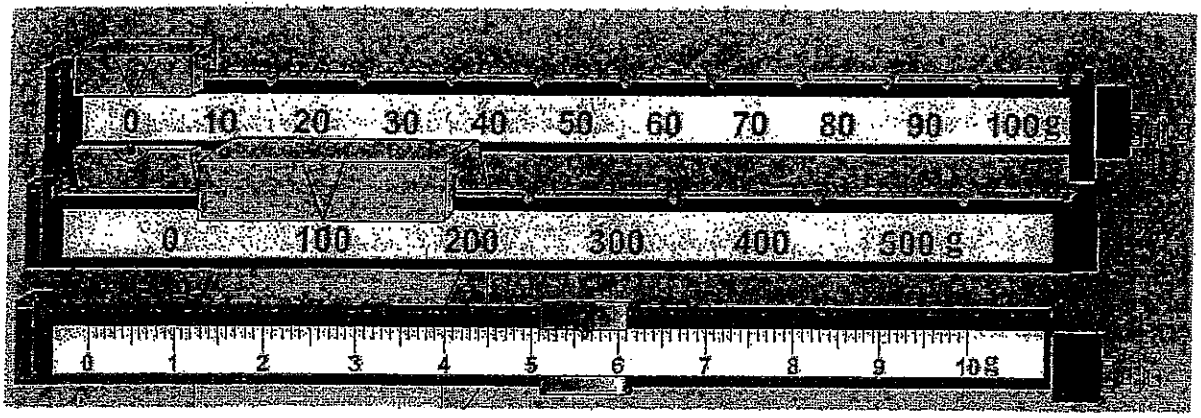

3. _____

Name: _____ Period: _____

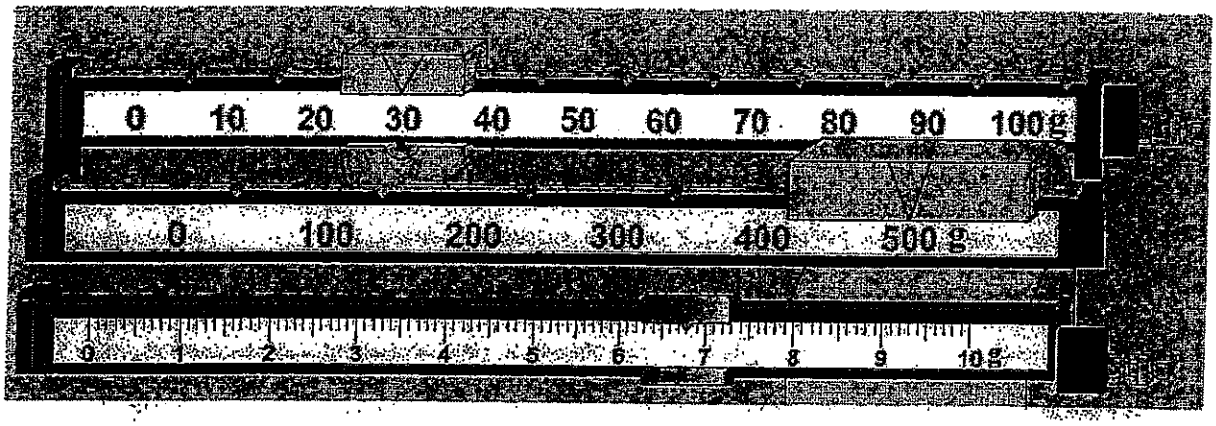

4. _____

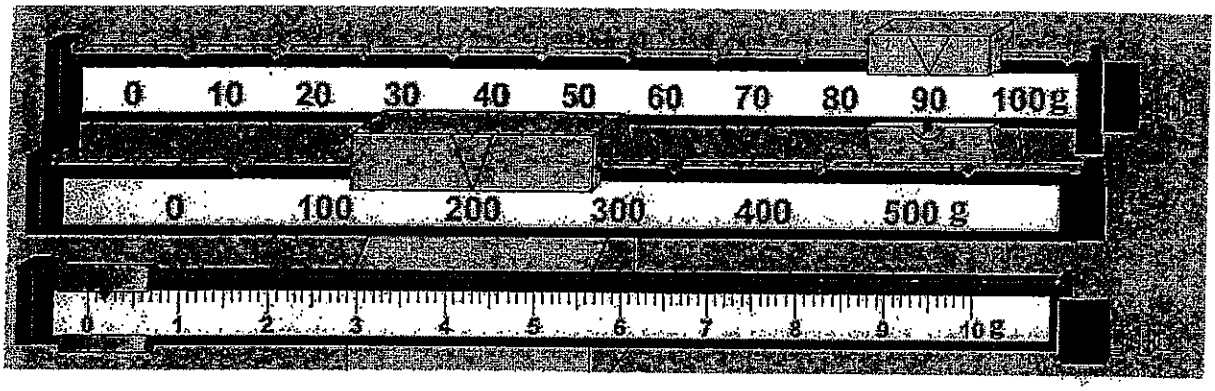

5. _____

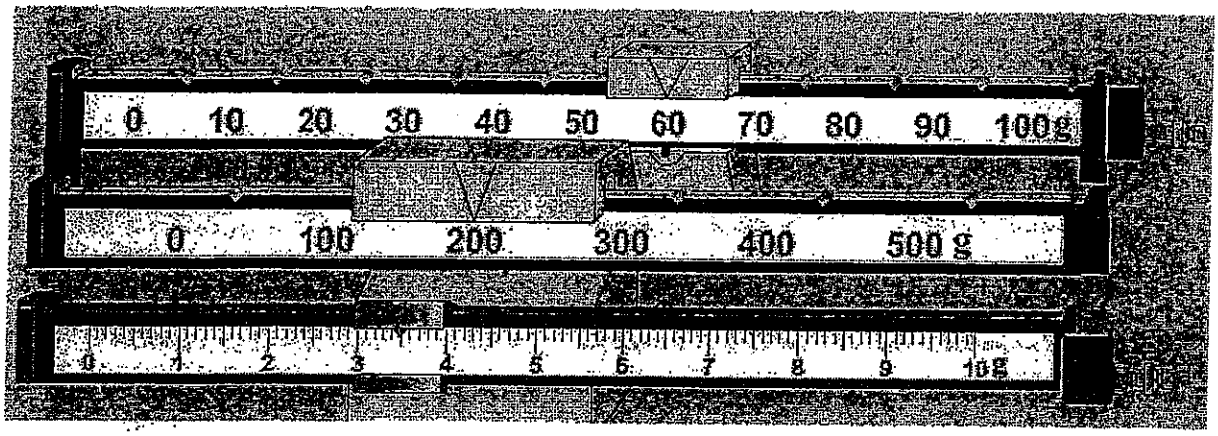

6. _____